Name: _____

PRACTICE WORKSHEET RIGHT TRIANGLE TRIGONOMETRY

Solve the below problems

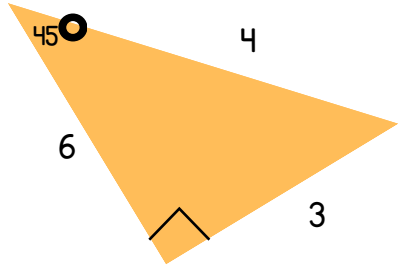

Find sin 45° in fraction form _____

Find cos 45° in fraction form _____

Find cos 45° in fraction form _____

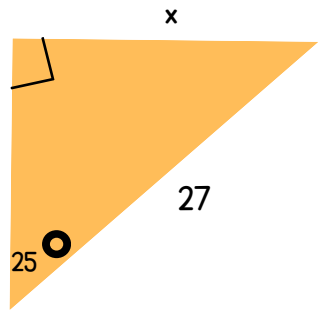

Find the value of x

_____

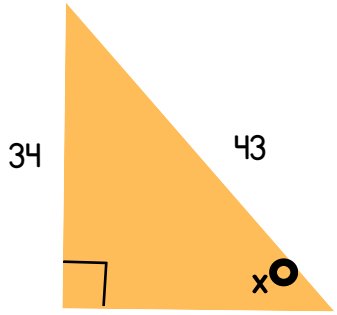

Solve for the missing angle for the below triangle

_____

Name: _____

PRACTICE WORKSHEET RIGHT TRIANGLE TRIGONOMETRY

Solve the below problems

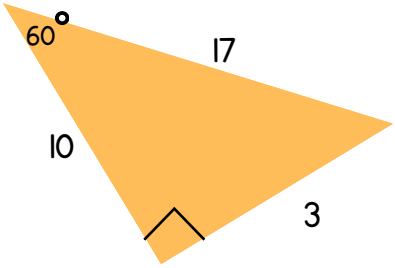

Find sin 60° in fraction form _____

Find cos 60° in fraction form _____

Find cos 60° in fraction form _____

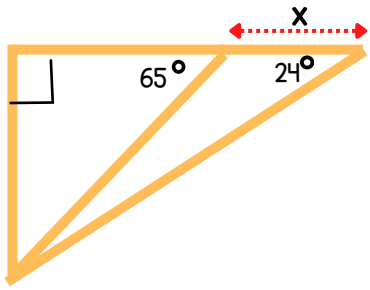

Find the value of x

_____

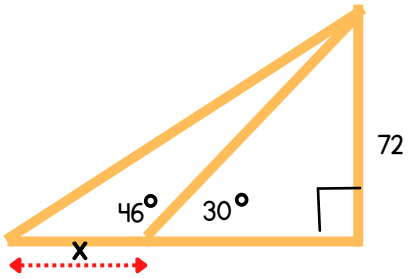

Solve for the missing angle for the below triangle

_____