ANSWER, FIND, and SHADE

ANSWERS

FINDING THE DISTANCE OF LINE SEGMENTS

Find the distance of each line segment. Round all answers to the nearest whole number.

1.

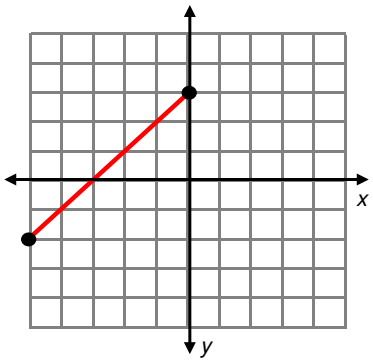

7

2.

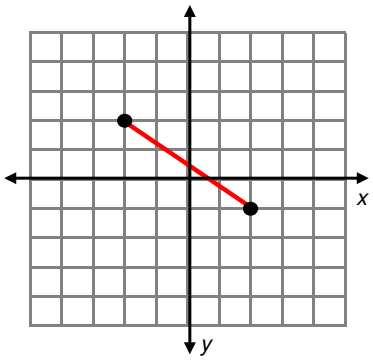

5

3.

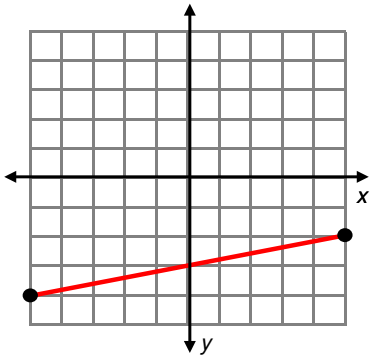

10

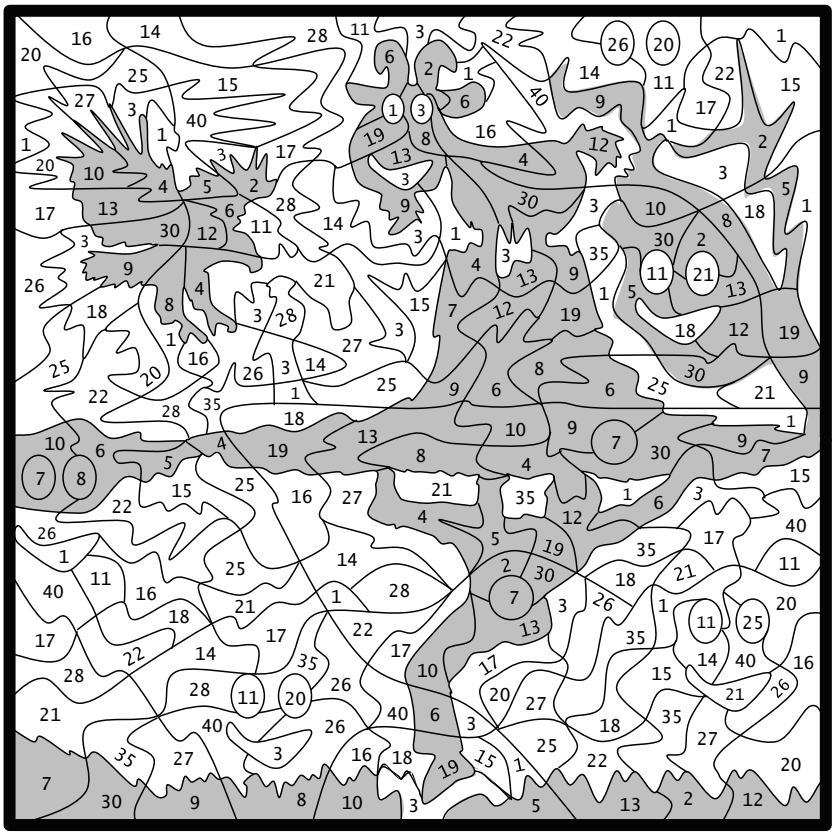

4.

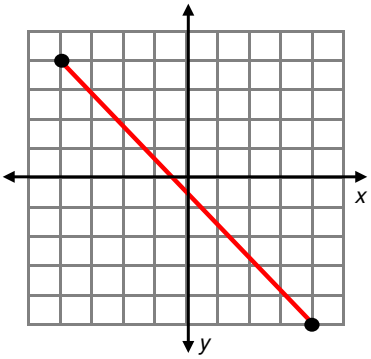

12

5.

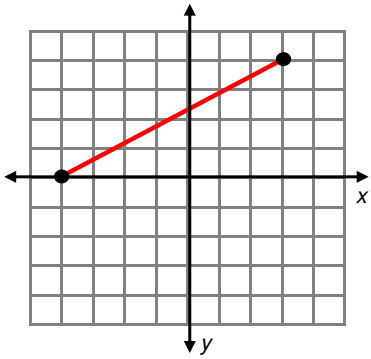

8

Find the distance between the two points. Round all answers to the nearest whole number.

6. (-18 , 4) , (10 , -7)

30

7. (-22 , -3) , (-21 , -1)

2

8. (3 , 29) , (-6 , 46)

19

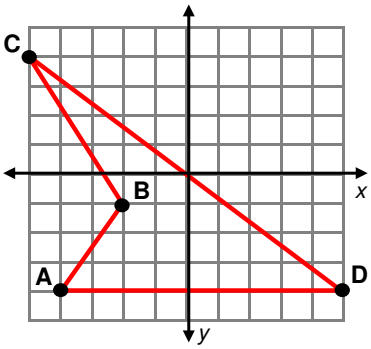

Use the figure to answer each question. Round all answers to the nearest whole number.

9. Find the distance $\overline{AD}$.

9

10. Find the distance $\overline{CD}$.

13

11. Find the distance $\overline{BC}$.

6

12. Find the distance $\overline{AB}$.

4