BASIC SUBTRACTION (-)

ANSWERS

SUBTRACTION TELLS HOW MUCH IS LEFT WHEN ONE AMOUNT IS TAKEN AWAY FROM ANOTHER.

Helpful Example

IF WE HAVE 4 STARS AND WANT TO SUBTRACT OR TAKE AWAY 1 STAR, WE WOULD WRITE IT LIKE THIS:

4 - 1

4 - 1, MEANS THERE ARE FOUR STARS AND WE NEED TO TAKE AWAY 1.

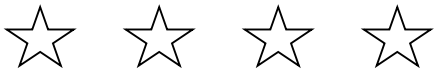

AFTER WE TAKE AWAY ONE STAR, WE HAVE THREE LEFT.

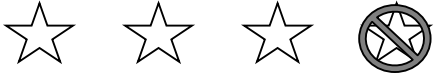

4 - 1 = 3

Now your turn. Use the shapes to help subtract.

5 elephants - 3 elephants

5 - 3 = **2**

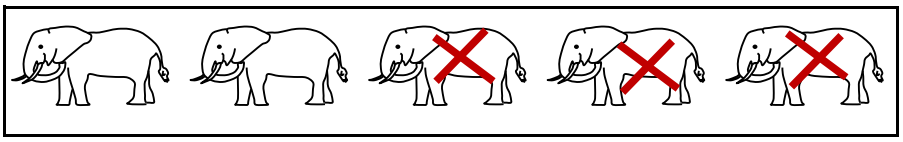

7 lions - 6 lions

7 - 6 = **1**

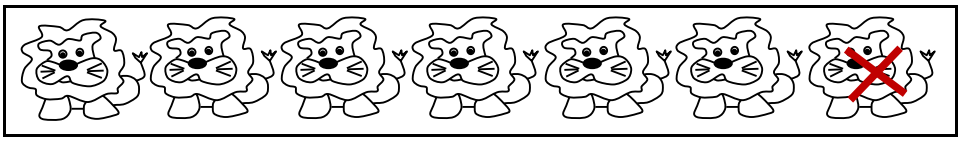

10 bikes - 4 bikes

10 - 4 = **6**

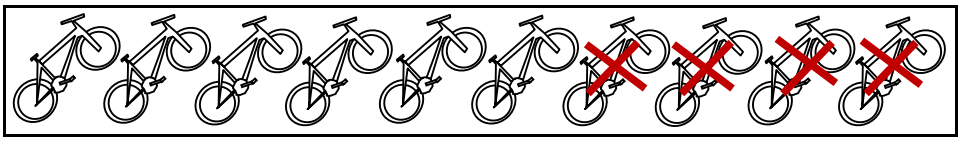

Read the problems below and draw the shapes to show your subtraction work.

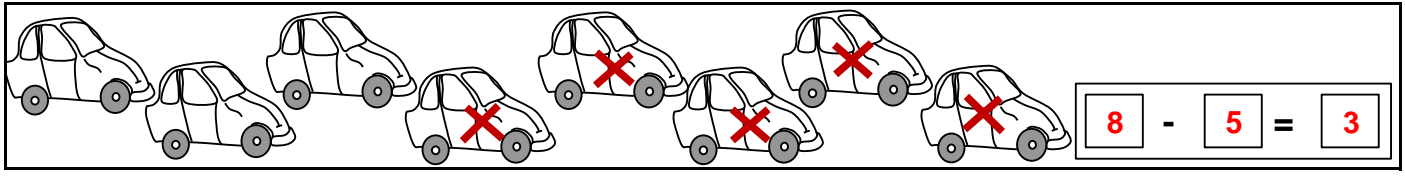

Mike had 8 cars but sold 5 of them. How many cars does he have left?

8 - 5 = 3

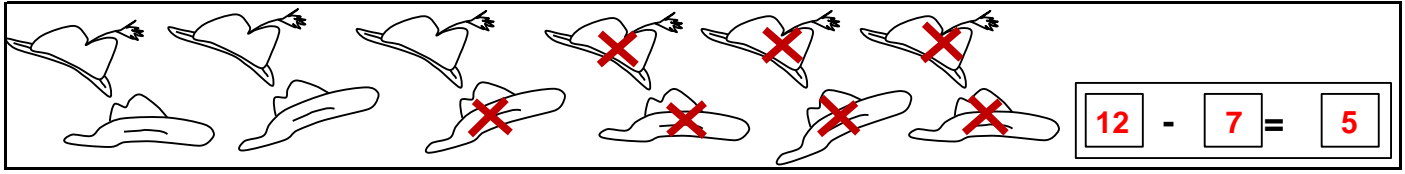

Mrs. Allys had 12 hats but lost 7 of them. How many hats does she have left?

12 - 7 = 5

You can also use lines to help subtract.

16 - 5 → 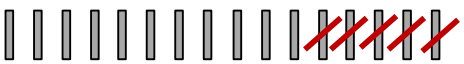 → 16 - 5 = **11**

20 - 12 → 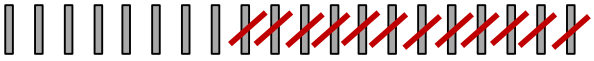 → 20 - 12 = **8**

ANSWER, FIND, AND SHADE

ANSWERS

SUBTRACTION

Choose three colors. As you solve the problems color in the shapes with the colors you selected. Use color one for all the answers that have the [1], color two for all the answers that have the [2], and color three for all the answers that have the [3].

COLORS [1] [2] [3]

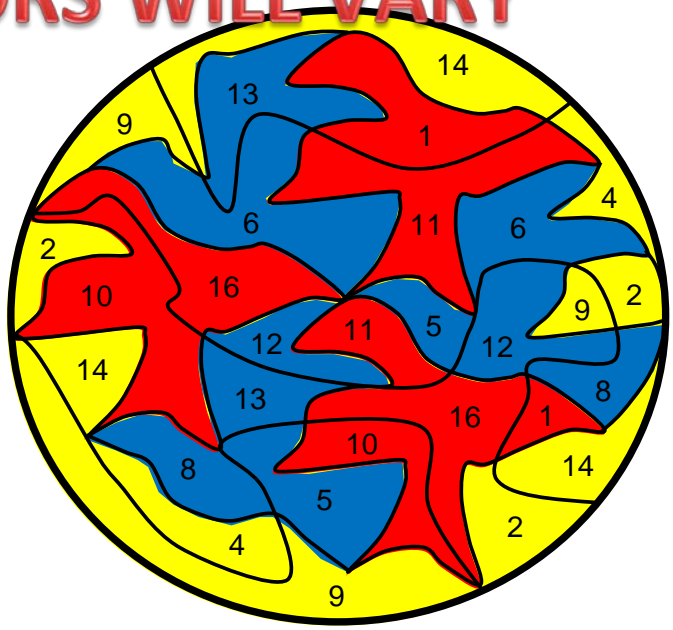

Picture 1

1	8	-	4	=	4
3	6	-	5	=	1
2	15	-	2	=	13
3	13	-	3	=	10
2	9	-	1	=	8
1	17	-	3	=	14
2	14	-	8	=	6
2	18	-	6	=	12
3	20	-	4	=	16
1	11	-	2	=	9
3	15	-	4	=	11
1	8	-	6	=	2
2	10	-	5	=	5

COLORS WILL VARY

COLORS [1] [2] [3]

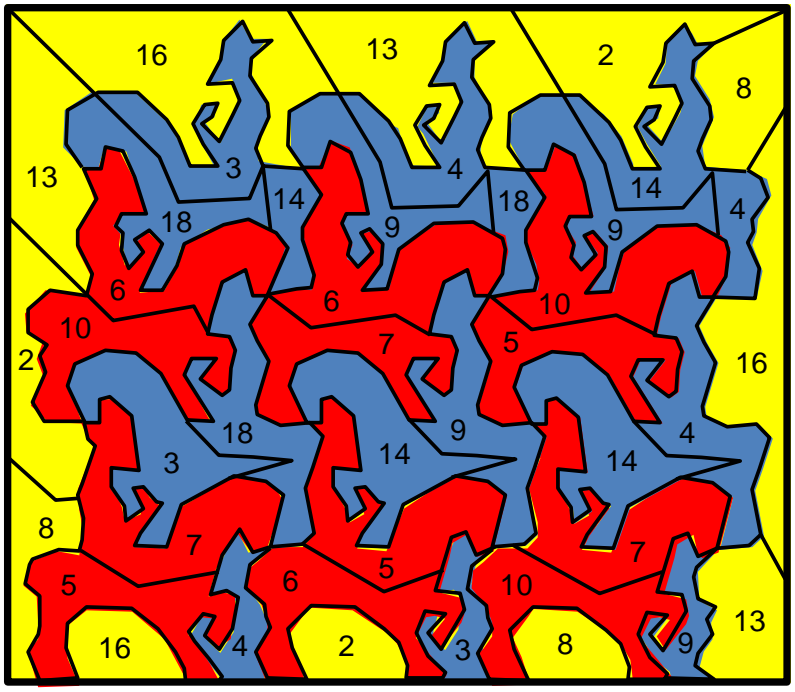

Picture 2

3	12	-	4	=	8
1	21	-	3	=	18
1	8	-	5	=	3
2	11	-	1	=	10
3	7	-	5	=	2
2	9	-	4	=	5
1	15	-	11	=	4
3	22	-	6	=	16
2	7	-	0	=	7
3	18	-	5	=	13
2	10	-	4	=	6
1	16	-	7	=	9
1	15	-	1	=	14